NOME: _____

O CARTEIRO CHEGOU

FAÇA AS CONTAS USANDO OS ENVELOPES:

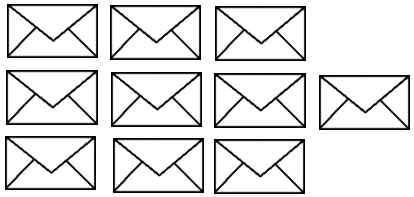

10 - 5 = _____

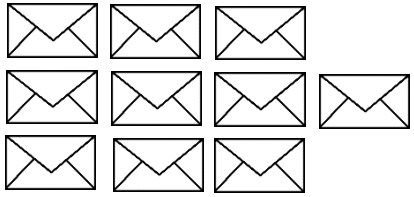

10 - 8 = _____

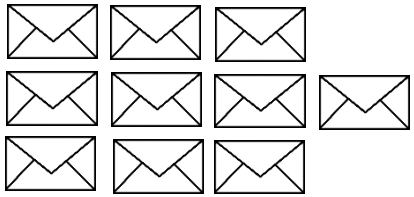

10 - 4 = _____

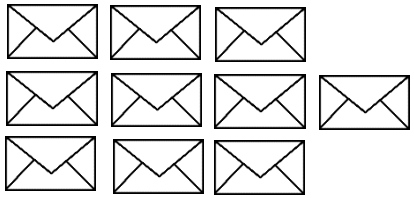

10 - 3 = _____

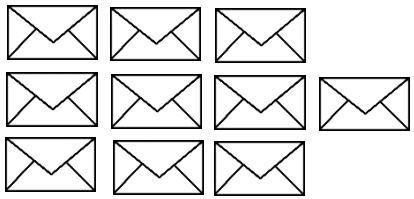

10 - 1 = _____

NOME: _____

O CARTEIRO CHEGOU

FAÇA AS CONTAS USANDO OS ENVELOPES:

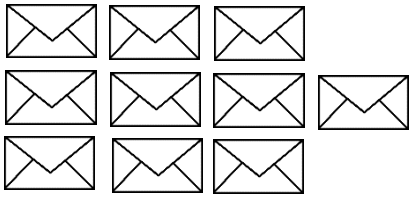

10 - 5 = _____

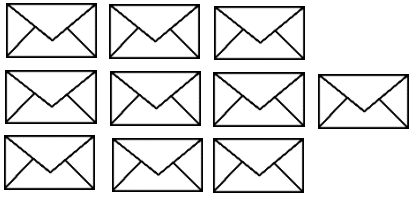

10 - 8 = _____

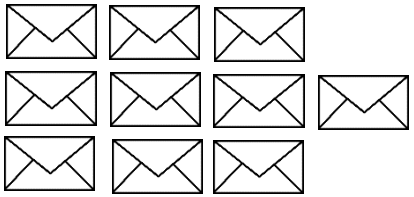

10 - 4 = _____

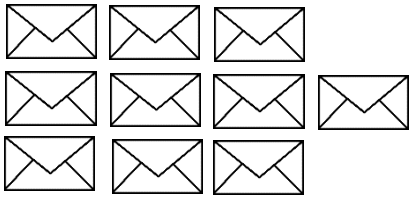

10 - 3 = _____

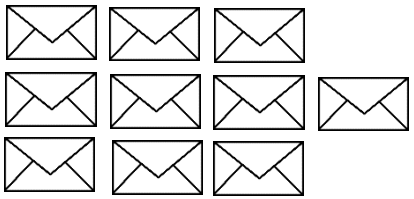

10 - 1 = _____